Cambridge O Level

Cambridge International Examinations
Cambridge Ordinary Level

GEOGRAPHY **2217/22**

Paper 2 **October/November 2014**

INSERT

2 hours 15 minutes

0364146368-I

READ THESE INSTRUCTIONS FIRST

This Insert contains Photographs A and B for Question 5, Figs 8 and 9 and Table 2 for Question 7, and Fig. 13 and Tables 4 and 6 for Question 8.

The Insert is **not** required by the Examiner.

This document consists of **9** printed pages and **3** blank pages.

DC (LK/JG) 81427/2
© UCLES 2014

CAMBRIDGE International Examinations

https://xtremepape.rs/

Photograph A for Question 5

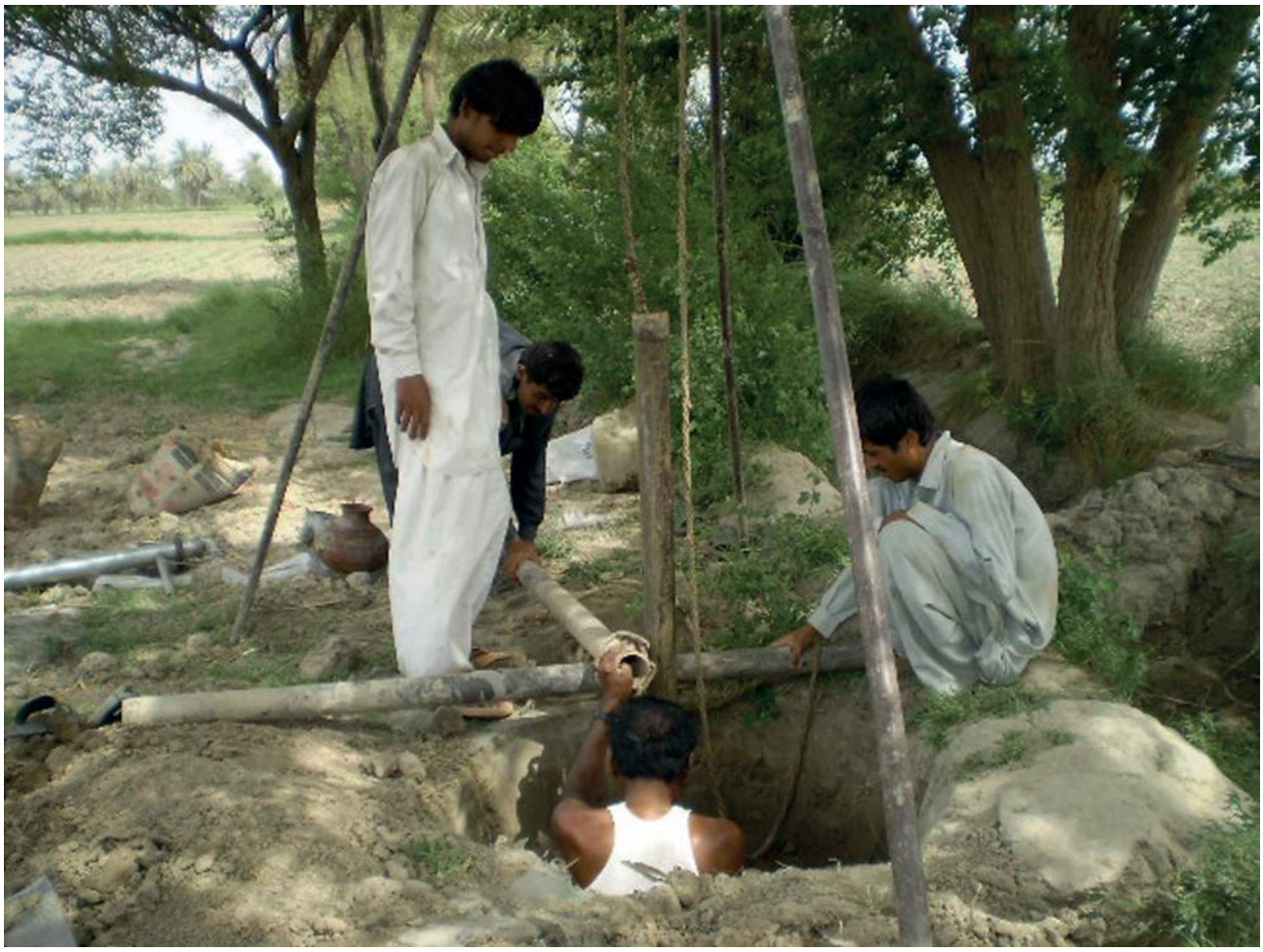

© UCLES 2014

https://xtremepape.rs/

Photograph B for Question 5

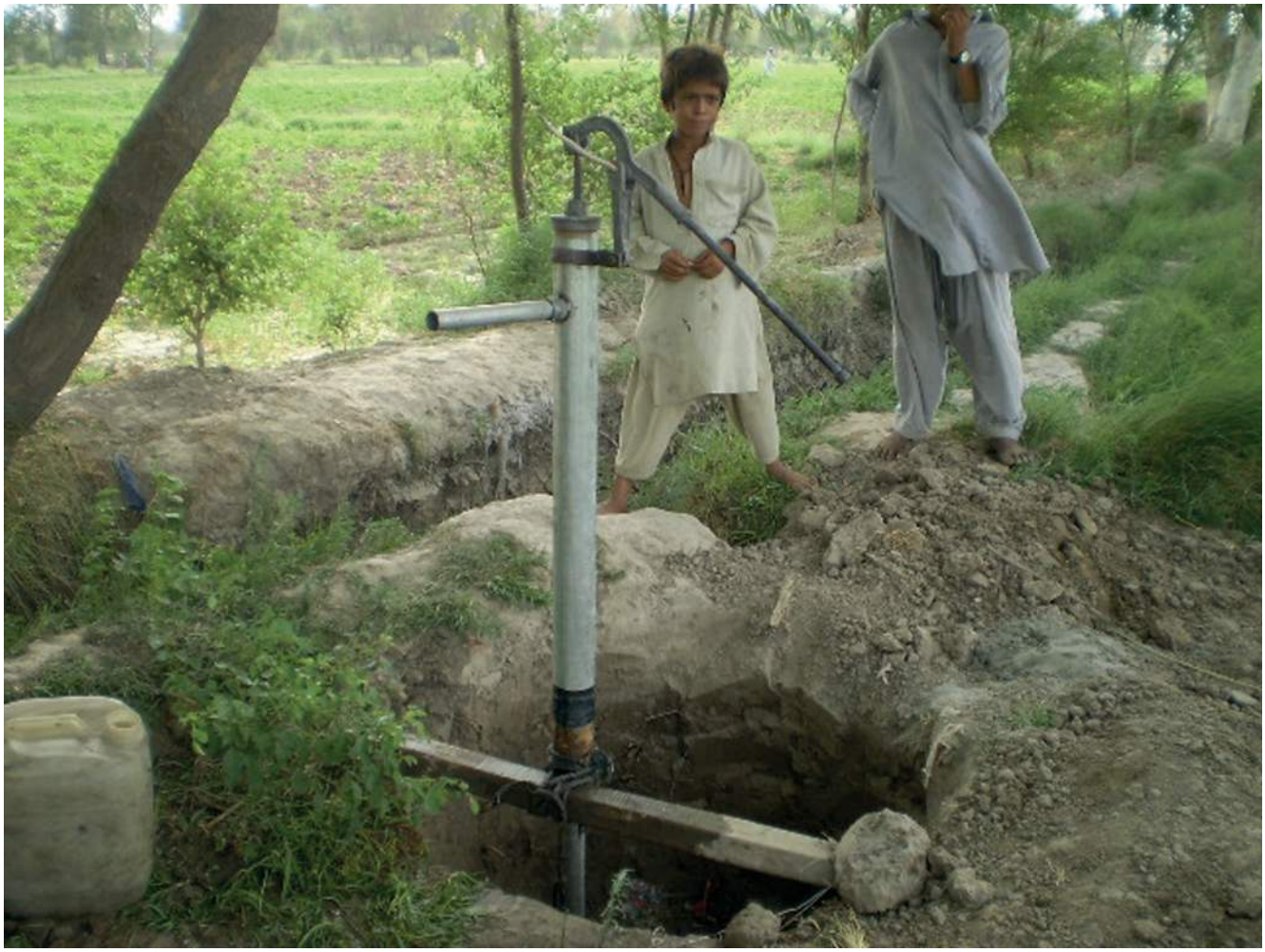

https://xtremepape.rs/

Fig. 8 for Question 7

Textbook example of a beach cross-section

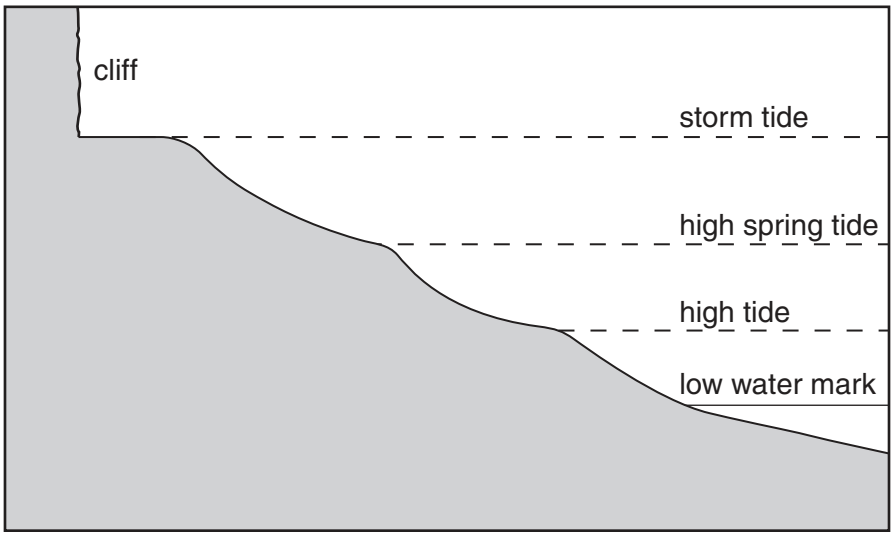

© UCLES 2014

https://xtremepape.rs/

Fig. 9 for Question 7

Measuring the beach cross-section

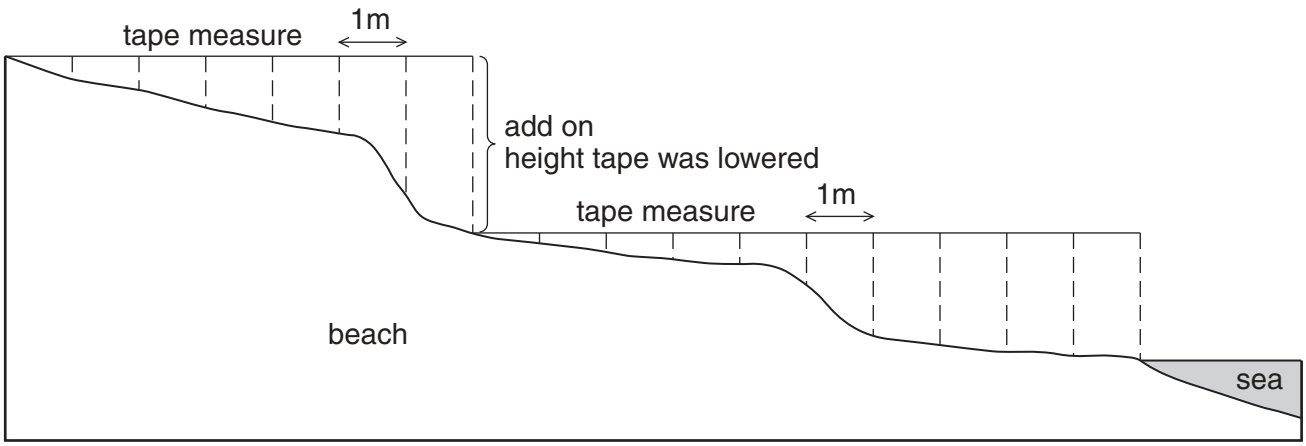

Method

1 Stretch the tape measure across the beach from the cliff to the sea. A student holds the tape measure at each end.

2 Use a clinometer (or spirit level) to make sure the tape measure is horizontal.

3 Measure the difference in height between the tape measure and the surface of the beach in metres.

4 Repeat this measurement every metre across the beach.

5 If the difference in height becomes too big to measure, lower the tape measure back to the beach level again. Remember to add on the height which the tape was lowered each time.

https://xtremepape.rs/

Table 2 for Question 7

Results of students' measurements

Distance from cliffs (m)	0	1	2	3	4	5	6	7	8	9	10	11	12	13	14	15
Difference in height between tape measure and beach (m)	0.0	0.2	0.4	**0.5**	0.5	0.6	0.6	1.0	**1.1**	1.2	1.2	1.6	1.7	1.8	1.8	1.9
Length of pebble (cm)	18	15	20	14	13	14	11	**10**	2	9	7	10	5	1	1	**2**

© UCLES 2014

https://xtremepape.rs/

Fig. 13 for Question 8

Migration questionnaire

Age group:

16–30 ☐ ..... ☐ 51–70 ☐

Gender: Male ☐ Female ☐

1. What type of job do you do?

.....

2. Which country did you migrate from when you came to Saudi Arabia?

.....

Thank you for your help and time.

https://xtremepape.rs/

Table 4 for Question 8

Answers to Question 1: What type of job do you do?

Job	Number of workers
Cleaner	8
Construction site worker	5
Finance manager	1
IT Consultant	2
Maid	10
Nurse	2
Oil drilling engineer	3
Sales manager	2
Servant	7
Teacher	4
Waiter	6
Total	**50**

© UCLES 2014

https://xtremepape.rs/

Table 6 for Question 8

Twenty results from the questionnaire

Job	Migrated from
Cleaner	Philippines
Cleaner	Sri Lanka
Cleaner	Bangladesh
Construction site worker	India
Construction site worker	India
Finance manager	UK
IT Consultant	India
Maid	Philippines
Maid	Sri Lanka
Maid	Sri Lanka
Maid	Egypt
Nurse	Canada
Oil drilling engineer	UK
Sales manager	USA
Servant	Yemen
Servant	Indonesia
Servant	Philippines
Teacher	Australia
Waiter	Egypt
Waiter	Pakistan

© UCLES 2014

https://xtremepape.rs/

BLANK PAGE

© UCLES 2014

https://xtremepape.rs/

BLANK PAGE

© UCLES 2014

https://xtremepape.rs/

BLANK PAGE

Copyright Acknowledgements:

Question 2 Fig. 4	© Global Times; 12 October 2011; www.globaltimes.cn.
Question 3 Fig. 5	© The Met Office; Crown Copyright; 2007.
Question 5 Photographs A & B	© Pervaiz Inayat.
Question 6 Fig. 7	© China Daily; 12 October 2011; www.chinadaily.com.cn.

Permission to reproduce items where third-party owned material protected by copyright is included has been sought and cleared where possible. Every reasonable effort has been made by the publisher (UCLES) to trace copyright holders, but if any items requiring clearance have unwittingly been included, the publisher will be pleased to make amends at the earliest possible opportunity.

Cambridge International Examinations is part of the Cambridge Assessment Group. Cambridge Assessment is the brand name of University of Cambridge Local Examinations Syndicate (UCLES), which is itself a department of the University of Cambridge.

© UCLES 2014

https://xtremepape.rs/